Name _____ GT#_____

**ECE2030b- HW-7 Due Wednesday Dec. 5, 2002** – Memory, Assembly

**Memory.**

A. Complete the table below. A "2M x 16" memory has 2M words of 16 bits.

| Memory | Total Bits | # of addresses | # of address lines | # of data lines |
|---|---|---|---|---|
| **1M x 8** | | | | |
| **1K by 4** | | | | |
| **64K x 16** | | | | |
| **4M x 32** | | | | |

B. Show how to connect these 1M x 16 chips to make a 1M by 32 memory.

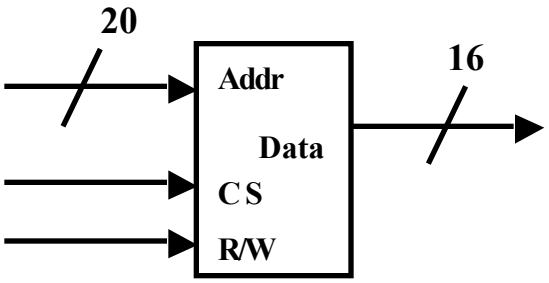


C.

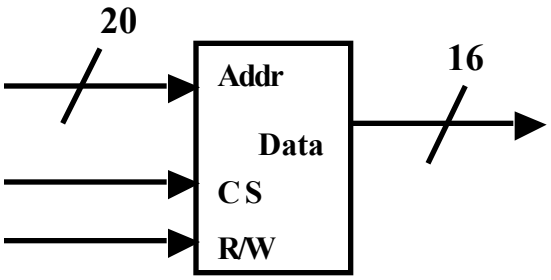

Name _____

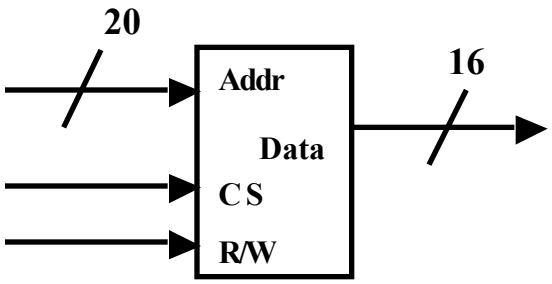

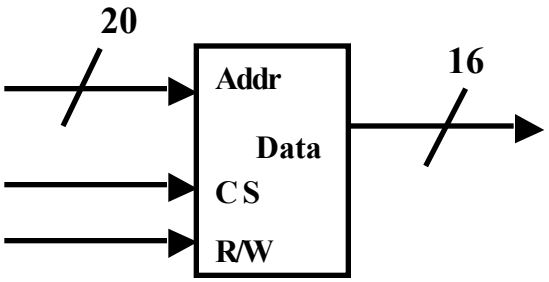

C. Show how to connect these 1M x 16 chips to make a 2M by 16 memory. The data outputs are three-state bus drivers.

**Assembly**. D. Write in R4000 assembly language the commands to do the following:

Compare two variables, X and Y. If X >= Y then do a non-relative jump to the instruction whose address is in register $5. Use the SLT instruction.

X is in memory address 0x00002800. Y is in memory address 0x00003900.

E. What is the offset address (in 19-bit hex) for the BEQ instruction below to branch back to label "loop"?

```
loop:  add   $2, $3, $2
       beq   $2, $6, _____
```